1.

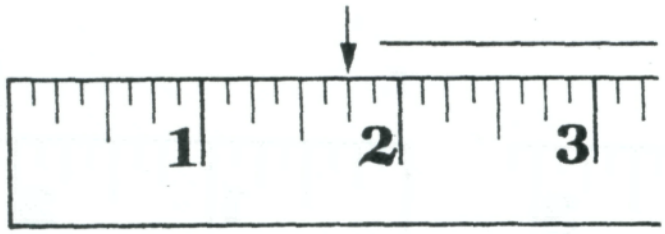

2.

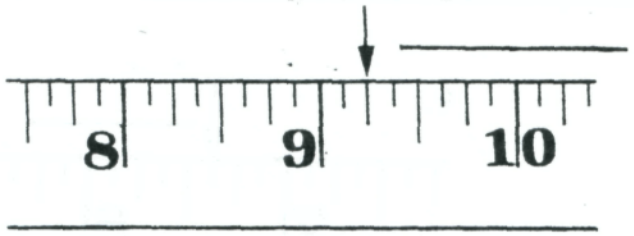

(Notice that the next four rulers are marked in **16ths** of an inch.)

3.

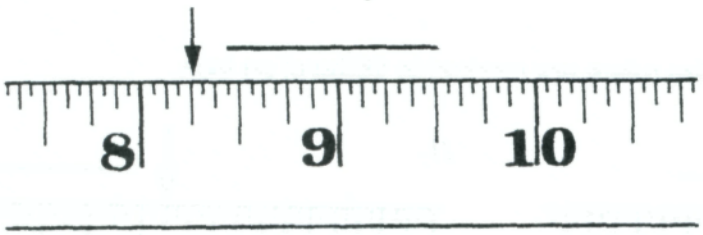

4.

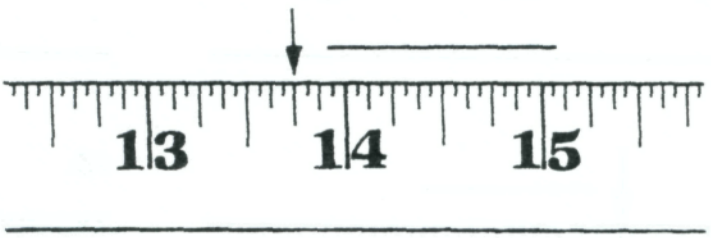

5.

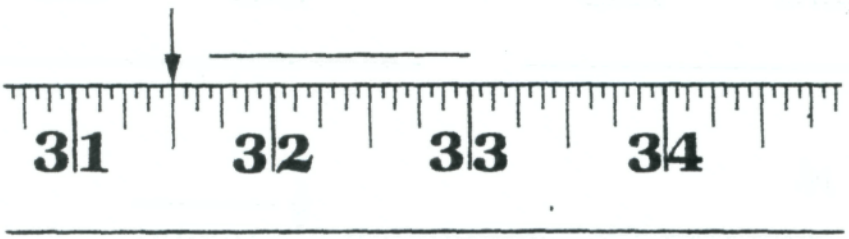

6.

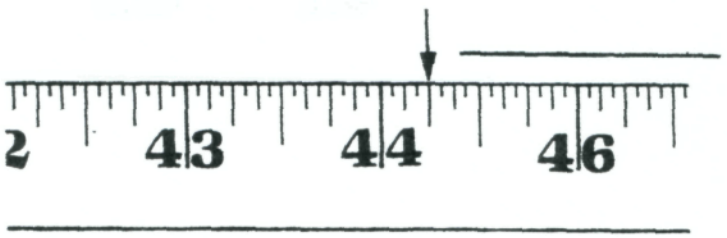

On each of the following rulers, what measurement does the arrow point to?

7.

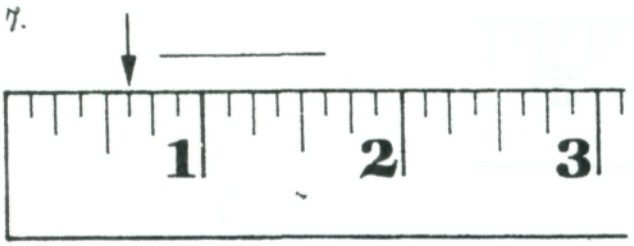

8.

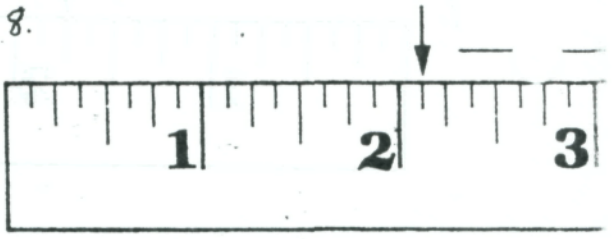

9.

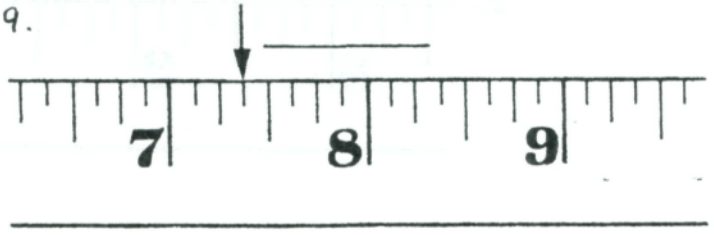

NOTICE that the next five rulers are marked in **16ths** of an inch.

10.

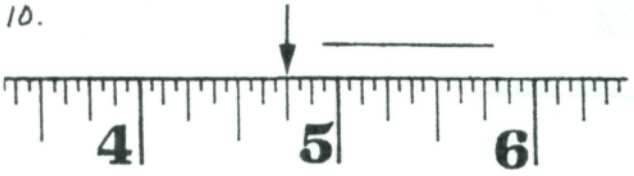

11.

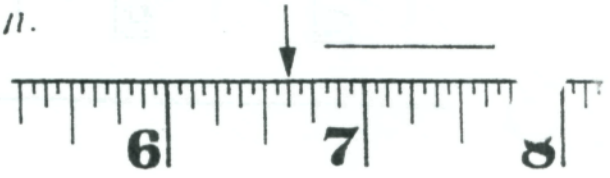

12.

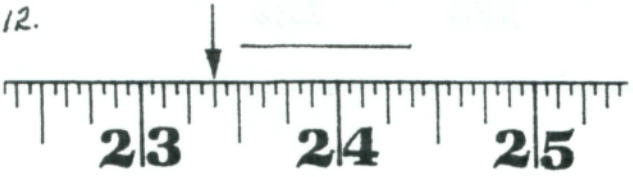

13.

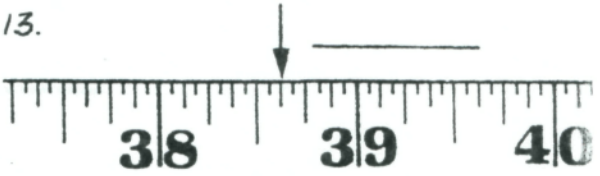

14.

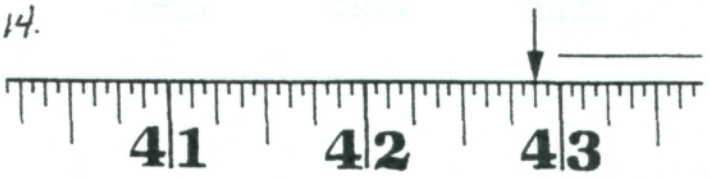

15.

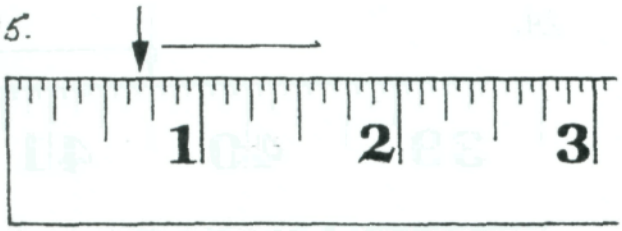

16.

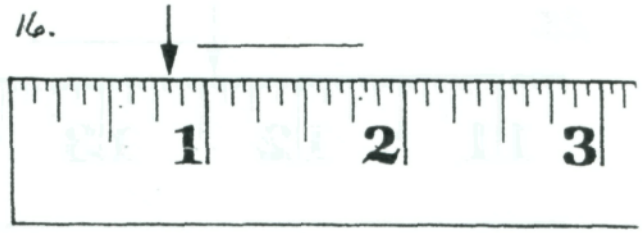

17.

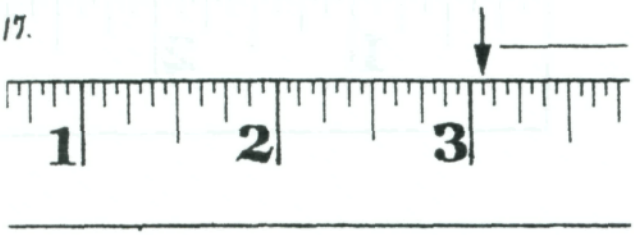

18.

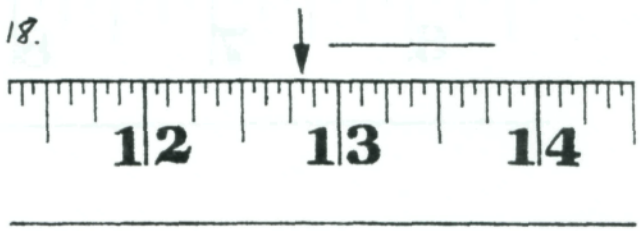

19.

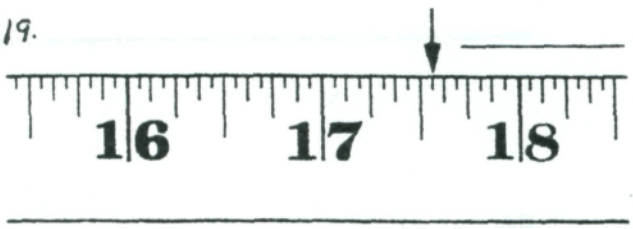

20.

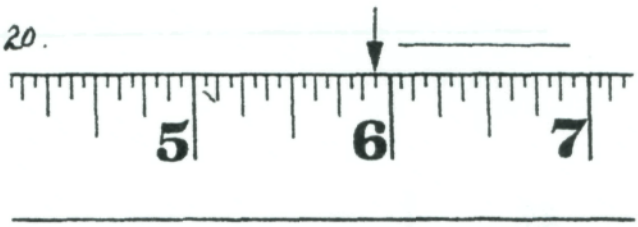

21.

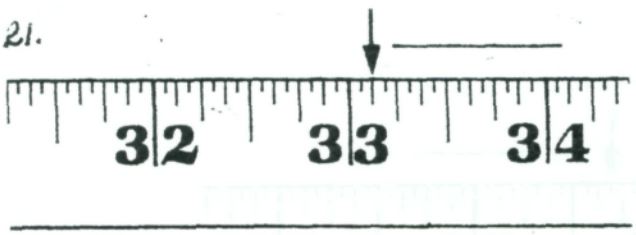

22.

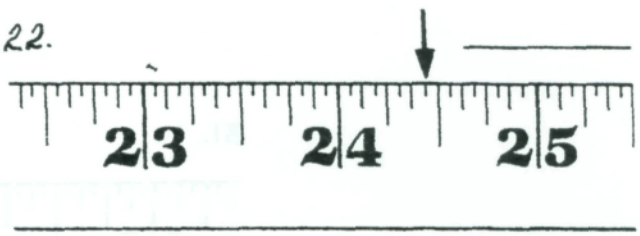

In each of the following, what measurement does the arrow point to?

23.

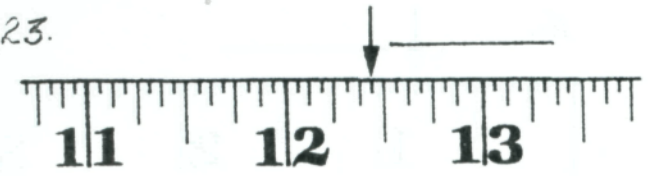

_____

24.

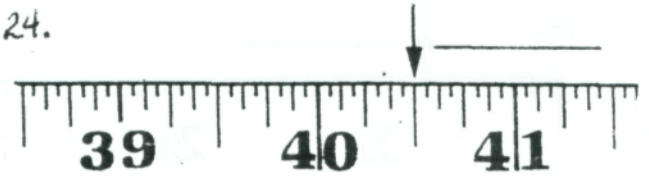

_____

25.

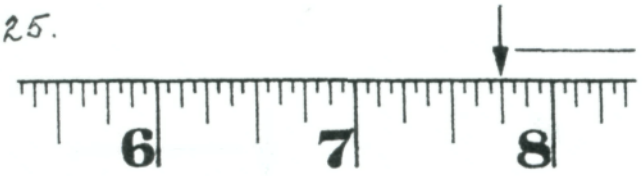

_____

26.

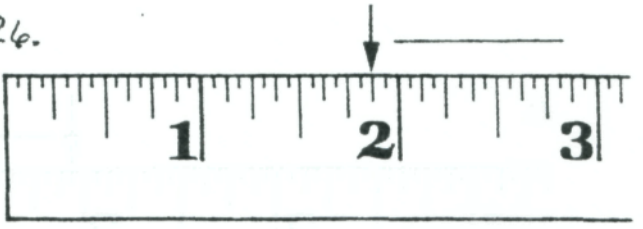

_____

27.

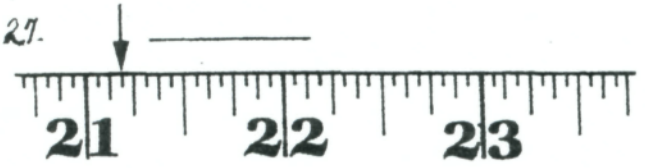

_____

28.

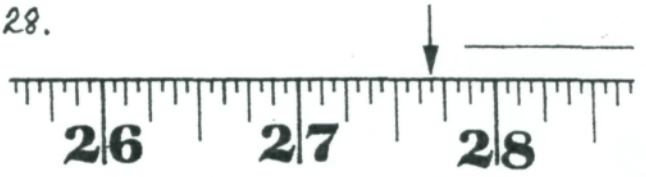

_____

29.

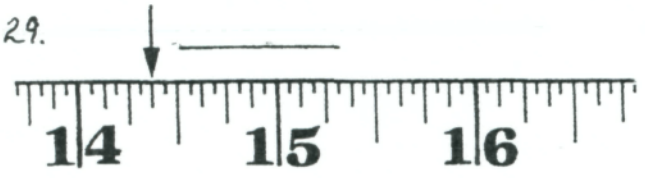

_____

30.

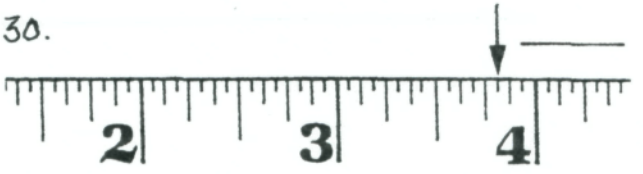

_____

31.

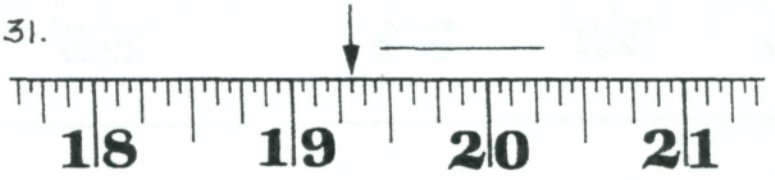

_____